End of Grade 3 I.R.P.

Beginning of Grade 4

Diagnostic Math Assessment

Last updated: February 5, 2008

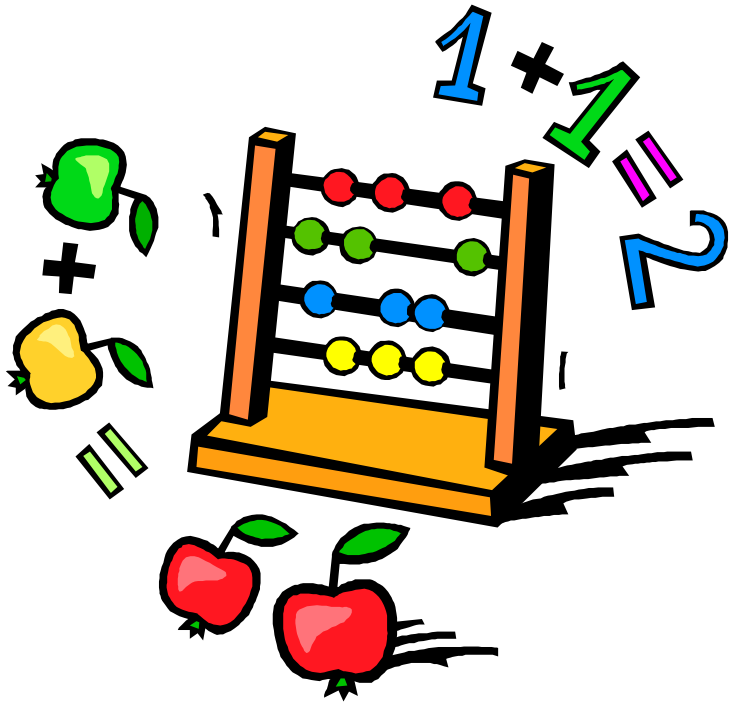

WNCP
Edition

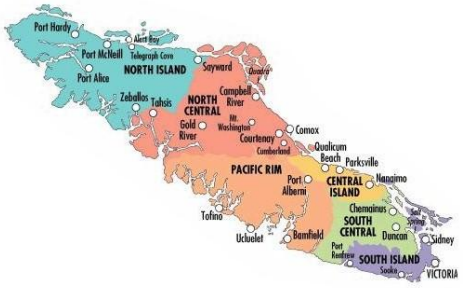

Vancouver IslandNet

1)

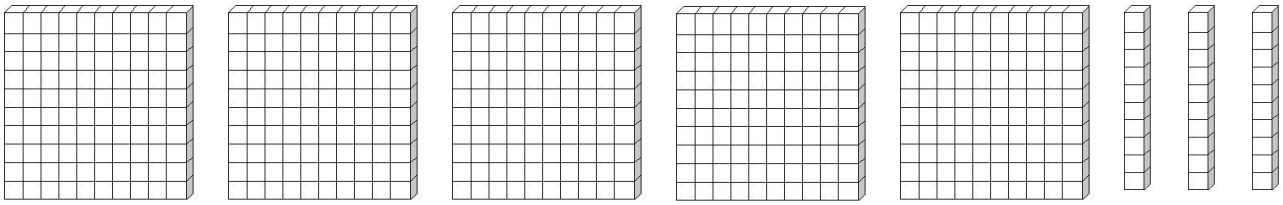

What number is shown by the blocks?

A 35

B 53

C 503

D 530

2)

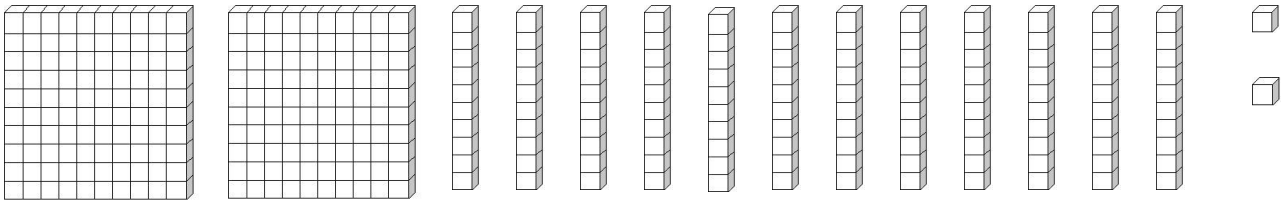

What number is shown by the blocks?

A 16

B 222

C 322

D 342

3) What is the value of the underlined digit?

9<u>8</u>6

A Eight

B Eighty

C Eighty-six

D Eight hundred

4) Which set of numbers are ordered from **greatest** to **least**?

A 605, 709, 711, 714

B 605, 714, 711, 709

C 714, 711, 605, 709

D 714, 711, 709, 605

5) Which picture shows $\frac{2}{5}$ of the animals are dogs?

A 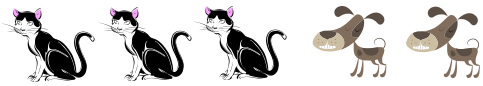

B 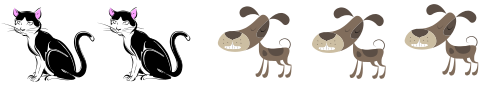

C 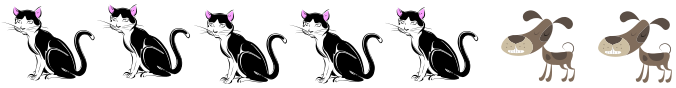

D 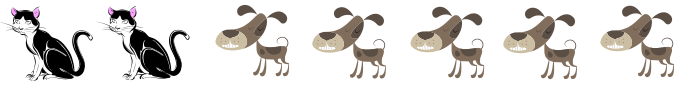

6)

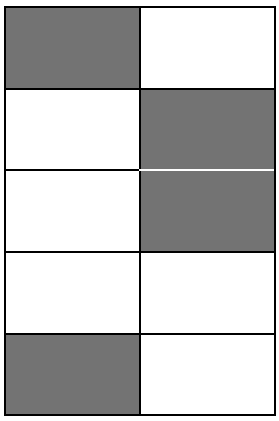

Which fraction of the shape is shaded?

A $\frac{10}{10}$

B $\frac{6}{10}$

C $\frac{4}{6}$

D $\frac{4}{10}$

7) Timmy was on page 257.
Then he read 36 more pages.
How many pages did Timmy read in all?

A 221

B 283

C 293

D 2813

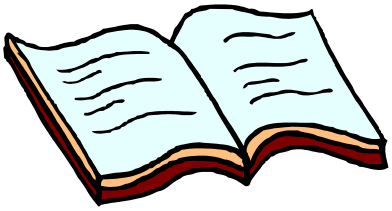

8) Bob had 43 hockey cards.
Grant had 49 hockey cards.
About how many do they have together?

A 100

B 90

C 80

D 70

9) Donna got a new bag of 200 marbles.
She now has 638 marbles.
How many did she start with?

A 338

B 438

C 538

D 838

10) In Lisa's garden, there are five rows of tomato plants.
There are four plants in each row.
How many plants are there in all?

A 15

B 20

C 25

D 30

11)

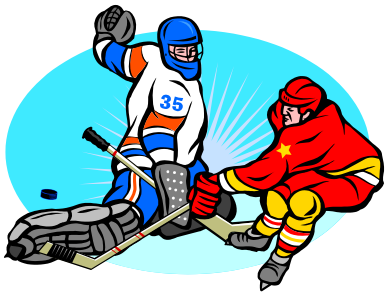

A hockey team has 6 children on each team.
How many teams can be made with 30 children?

A 5

B 6

C 24

D 36

12) If the pattern continues, what are the next three numbers?

375, 400, 425, __, __, __

A 450, 475, 500

B 450, 525, 550

C 400, 375, 350

D 500, 575, 650

13) If the pattern continues, what number comes next?

9, 13, 17, 21, __

A 22

B 24

C 25

D 29

14)

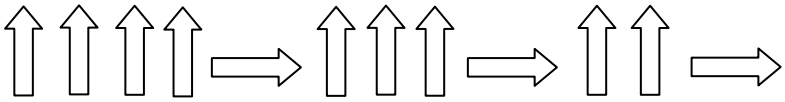

What symbol comes next in the pattern?

A 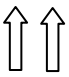

B 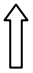

C 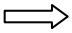

D 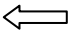

15)

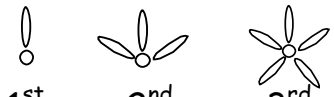

How many petals will be on the 5th flower?

1st 2nd 3rd 4th 5th

Flower	Petals
1st	1
2nd	3
3rd	5
4th	
5th	?

A 7

B 8

C 9

D 10

16) Which shape is a pentagon?

A 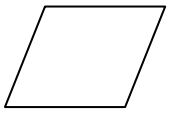

B 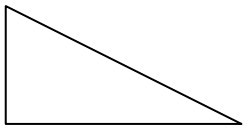

C 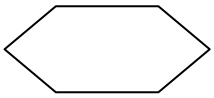

D 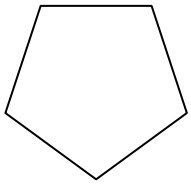

17)

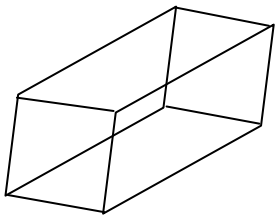

How many faces are on a rectangular prism?

A 2

B 4

C 6

D 8

18) Which solid has these faces? 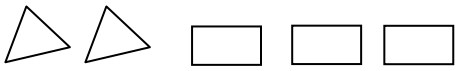

A 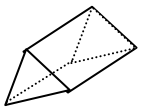

B 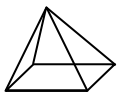

C 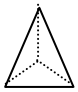

D 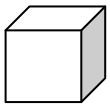

19)

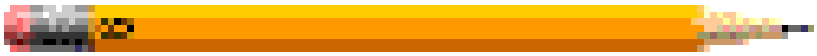

Which is the best unit to measure the length of a pencil?

A Millimetre

B Centimetre

C Metre

D Kilometre

20)

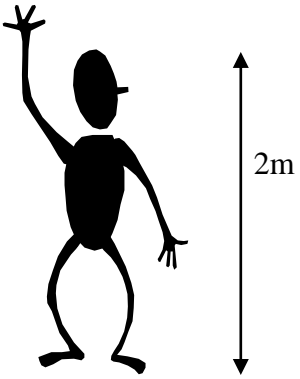

Steve's dad is 2m tall.
What is his height in centimetres?

A 20 cm

B 200 cm

C 1000 cm

D 2000 cm

21) One side of the square is 5m.
What is the perimeter (distance around the square)?

A 10m

B 15m

C 20m

D 25m

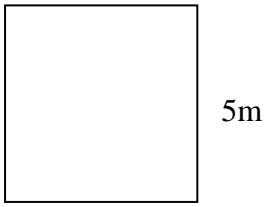

22) School starts at 9:00 a.m.
Recess begins 90 minutes later.
What time does recess begin?

A 9:30 am

B 10:00 am

C 10:30 am

D 11:00 am

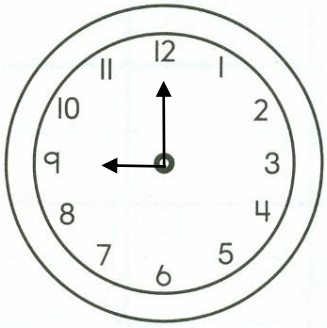

23) Bill has 90 cents.
He bought a notebook for 15 cents.
How much money does he have left?

A 15 cents

B 75 cents

C 90 cents

D 105 cents

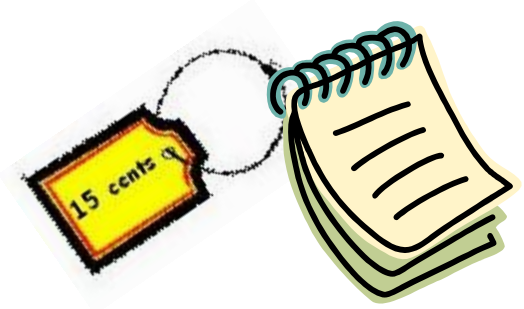

24) How many more juice boxes were sold on Friday than on Monday?

A 20

B 15

C 10

D 5

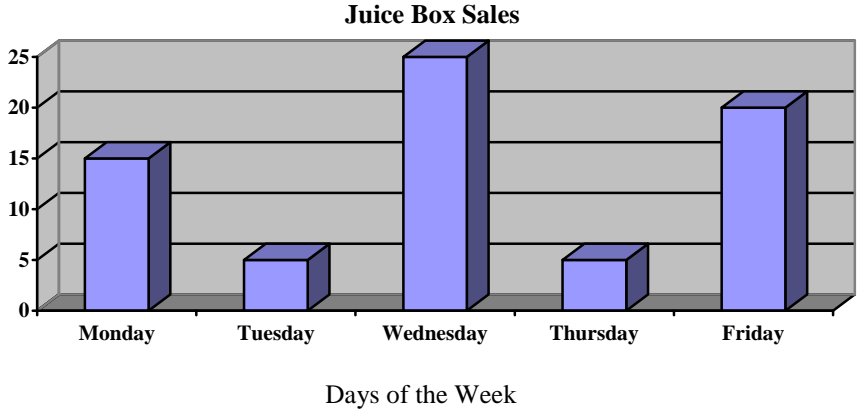

25) Favourite colour in a grade 4 class.

Blue	𝍸 𝍸
Green	| |
Orange	𝍸 |
Red	| | |
Purple	𝍸 |

How many more students liked Blue than Red?

A 3

B 7

C 10

D 13

■ End of Multiple Choice Questions ■

Problem Solving - Written Response

26)

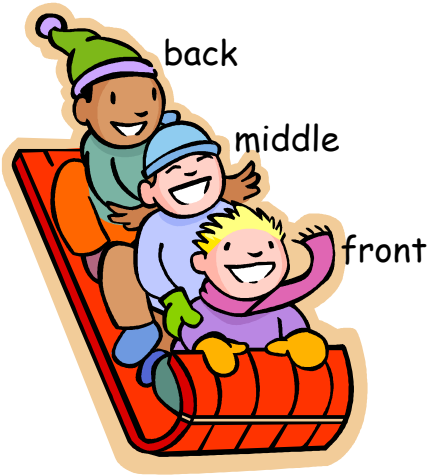

Three boys, Rick, Paul, and George, can sit on a sled.

- One boy is in the front
- One boy is in the middle
- One boy is in the back

Show all the possible ways they can sit on the sled by changing seats.
Please show all your work.

27) Alex had 80 cards.

- He gave 20 to Ravi
- He gave $\frac{1}{2}$ of the remaining cards to Susan.

How many cards did he give Susan?
Show your work.

BASIC MATH COMPUTATION from Grade 3
Show all your work

27 + 32 =	54 - 31 =	38 + 27 =	85 - 20 =
137 + 240 =	42 - 18 =	286 + 175 =	3 × 0 =
3 × 4 =	5 × 5 =	10 ÷ 2 =	18 ÷ 3 =
5 × 2 =	7 + ___ = 13	8 + 2 + ___ = 14	23 + 14 + 32 =

Answer Key

	Strand	
1.	D	(Number) Base Ten Blocks
2.	C	(Number) Base Ten Blocks
3.	B	(Number) Place Value
4.	D	(Number) Ordering
5.	A	(Number) Fractions
6.	D	(Number) Fractions
7.	C	(Number) Operations
8.	B	(Number) Estimation
9.	B	(Number) Operations
10.	B	(Number) Operations
11.	A	(Number) Operations
12.	A	(Patterns and Relationships)
13.	C	(Patterns and Relationships)
14.	B	(Patterns and Relationships)
15.	C	(Patterns and Relationships)
16.	D	(Shape and Space) Polygons
17.	C	(Shape and Space) Solids
18.	A	(Shape and Space) Solids
19.	B	(Shape and Space) Units of Measurement
20.	B	(Shape and Space) Measurement
21.	C	(Shape and Space) Measurement
22.	C	(Shape and Space) Time
23.	B	(Number) Operations - Money
24.	D	(Statistics and Probability) Bar Graph
25.	B	(Statistics and Probability) Data Analysis

Open-Ended Problems

26. Six combinations.

R	P	G
R	G	P
P	G	R
P	R	G
G	P	R
G	R	P

1	2	3	4
1 combo other than the one listed in the question	2 combos	3-4 combos	5-6 combos

27. He gave 30 cards to Susan.

1	2	3	4
- A start beyond copying that shows some understanding (ie. 80 + 20)	- Successfully reached a sub-goal - (ie. 80-20)	- Appropriate strategy applied but ignored a condition (ie. Evidence of a strategy to find half of 60 may be incorrect or not far enough	- Correct answer with appropriate strategy - Could have a copy or calculation error

Basic Math Computations

59	23	65	65
377	24	461	0
12	25	5	6
10	6	4	69

Quick Scale: Grade 3 Numeracy

This Quick Scale *is a summary of the criteria described in detail in the* Rating Scale *that follows. These criteria may apply at any time of the year, depending when specific skills or concepts are introduced.*

Aspect	Not Yet Within Expectations	Meets Expectations (Minimal Level)	Fully Meets Expectations	Exceeds Expectations
Snapshot	**The student may be unable to complete the task in a reasonable amount of time without one-to-one help.**	**The work satisfies most parts of the basic task correctly if the task resembles one recently explored in class, but work is flawed or incomplete. May need some assistance.**	**The student completes all parts of the basic task accurately in a familiar situation and explains the result. May need occasional consultation.**	**The student completes all parts of the task accurately and efficiently and explains the result; may develop an extension or alternative method.**
Concepts and Applications* ▪ recognizing mathematics *e.g., money, measurement, chance, data) ▪ selecting and applying concepts and skills ▪ estimates, predictions	▪ has difficulty applying mathematical concepts to everyday problems ▪ needs one-to-one support to select and apply appropriate concepts, skills, and strategies ▪ estimates and predictions are often guesses; may be wildly illogical	▪ with prompting, identifies ways to apply everyday mathematics to everyday problems similar to those previously explored ▪ for problems similar to those recently experienced, selects and applies some appropriate concepts, skills, and strategies ▪ in familiar situations, most estimates and predictions are within the bounds of logic	▪ can identify ways to use mathematical concepts and skills to solve everyday problems ▪ for problems similar to those recently experienced, selects and applies appropriate concepts, skills, and strategies ▪ in familiar situations, makes logical estimates and predictions	▪ may independently find ways to apply mathematics to everyday problems ▪ selects and applies appropriate concepts, skills, and strategies to solve problems; efficient; may take an innovative approach ▪ makes logical estimates and predictions in both familiar and novel situations
Strategies and Approaches ▪ procedures ▪ analyze problems ▪ verify solutions (estimates, calculators, inverse operations, mental math)	▪ requires ongoing help to follow modelled procedures and complete tasks ▪ unable to analyze simple problems to develop a plan ▪ unable to verify answers	▪ attempts to follow modelled procedures, but may confuse order or make an inappropriate choice ▪ may need help to analyze simple problems and make a plan ▪ needs help to verify answers	▪ follows modelled procedures ▪ analyzes problems to develop a plan ▪ with prompting, verifies answers or results using mental math, calculators, estimations, or inverse operations	▪ follows modelled procedures; may find an alternative procedure ▪ analyzes problems to develop an efficient plan ▪ independently verifies answers or results using mental math, calculators, estimation, or inverse operations
Accuracy ▪ calculations ▪ using tools (e.g., standard and nonstandard measures) ▪ recording (e.g., measures, patterns)	▪ may include major errors in recording or calculations	▪ may include some recording or calculation errors; comparisons are generally reasonable	▪ recording and calculations are generally accurate; may be minor errors	▪ accurate recording and calculations, including units, may use mental math
Representation and Communication ▪ representing numbers ▪ presenting work ▪ demonstrating procedures; explaining results	▪ difficulty reading and writing numerals over 100 ▪ work may be unclear, confusing ▪ unable to explain or demonstrate tasks	▪ reads and writes numerals to 1000; some errors ▪ work is hard to follow in places ▪ with prompting, repeats parts of explanations or demonstrations	▪ reads and writes numerals to 1000 ▪ work is generally clear and easy to follow ▪ explains processes and results in own words; may repeat demonstrations the teacher has given	▪ fluently reads and writes numerals over 1000 ▪ work is clear, detailed, and well-organized ▪ explains processes and results in own words, using mathematical language; demonstrates strategies and processes

* You may want to list key curriculum concepts or skills for a particular task.

_____ _____ _____

_____ _____ _____